GYAKOROLJ VELEM!

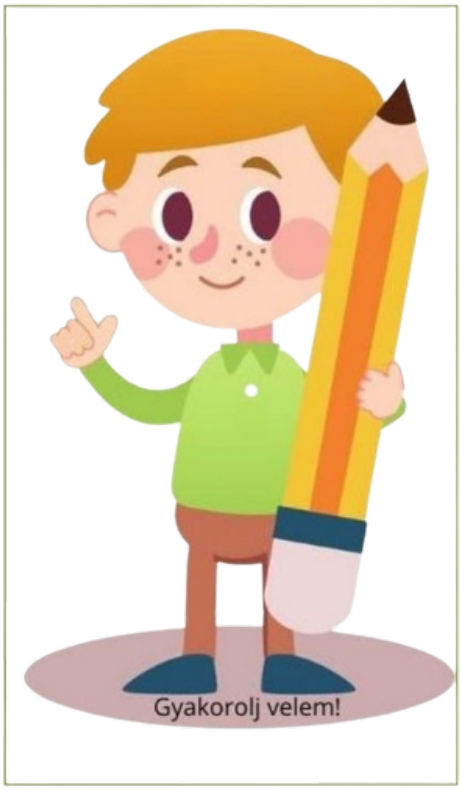

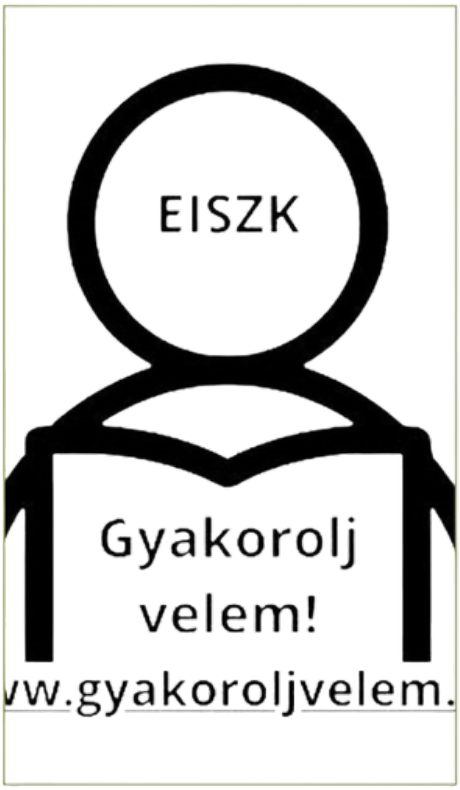

SZÁMOLÁS - 2025

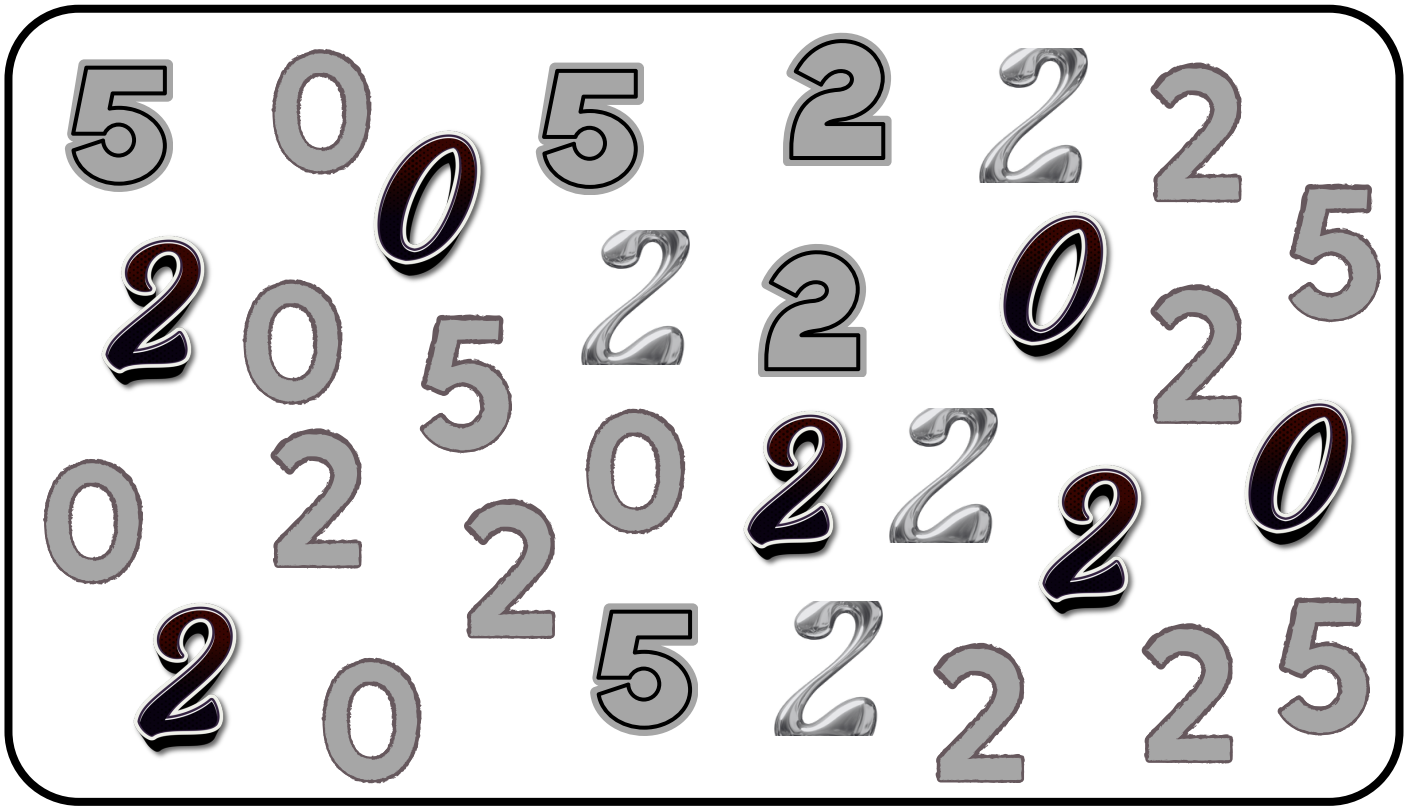

Számolj 2025-ben is!
Számkör: 10

2	+	0	+	2	+	5	=	
2	+	0	-	2	+	5	=	
2	-	0	+	2	+	5	=	
2	-	0	-	2	+	5	=	

2	0	2	5	2	0	2	5

Számolj 2025-ben is!
Számkör: 100

2	+	0	*	2	+	5	=	
2	-	0	:	2	*	5	=	
2	*	0	+	2	*	5	=	
2	-	0	-	2	+	5	=	
2	+	0	*	2	*	5	=	
2	-	0	*	2	*	5	=	

2	0	+	2	+	5	=		
2	0	+	2	-	5	=		
2	0	-	2	+	5	=		
2	0	-	2	-	5	=		
2	0	*	2	+	5	=		
2	0	:	2	*	5	=		
2	0	+	2	5	=			

Számolj 2025-ben is!
Számkör: 10 000
Az eredmény és a művelet színe legyen azonos!

2025+2025	2025-2025	2205*2
2025+2052	2502-2025	2052*2
2052+2502	2520-2205	2502:2
2205+2502	2250-2052	2205:5

198	315	4554
4077	4050	441
1251	4104	4410
0	477	4707

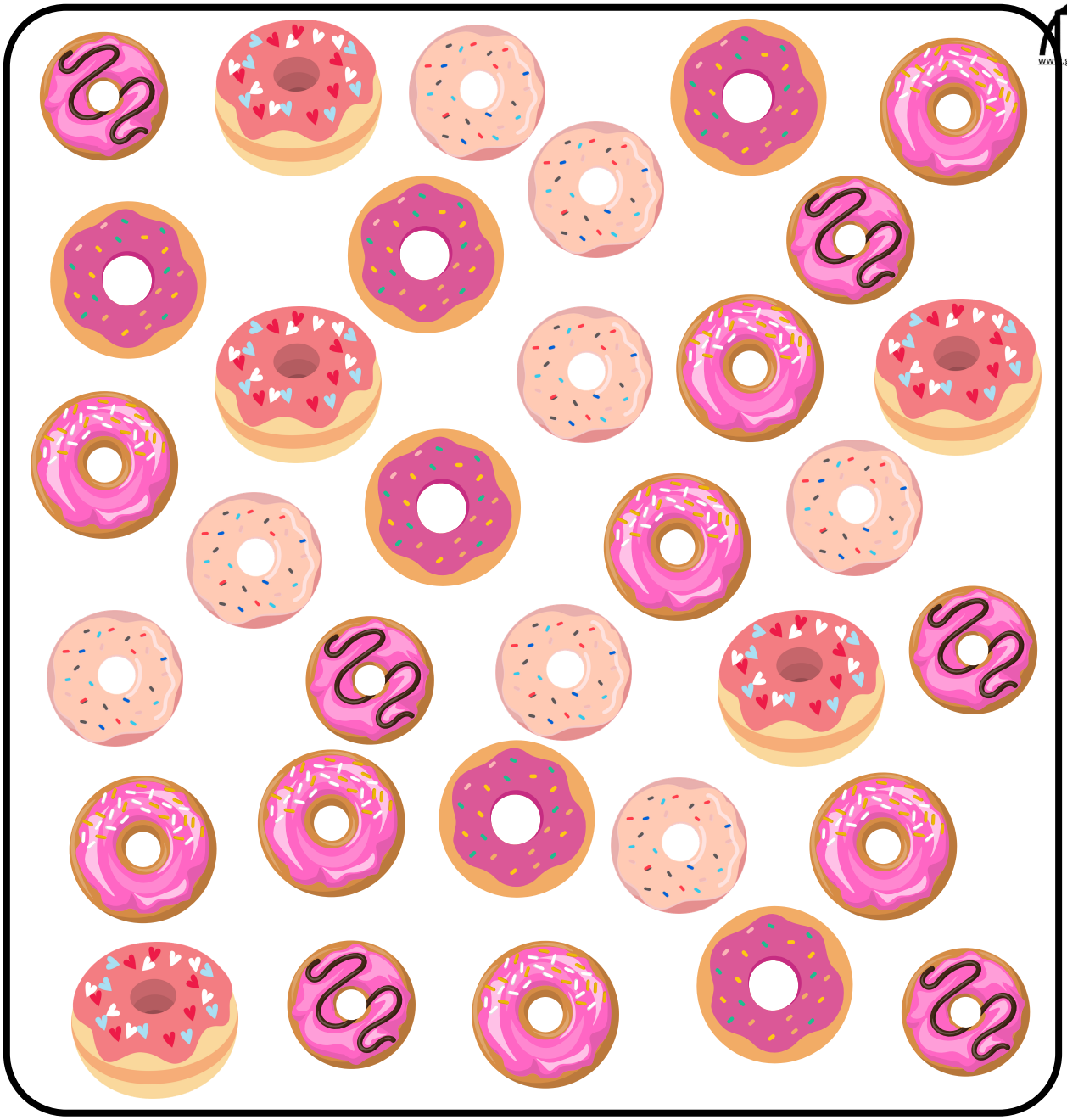

Számolj fánkokat!

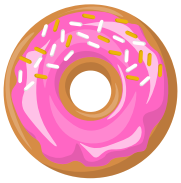	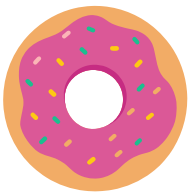	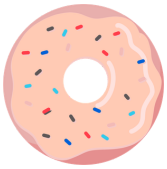	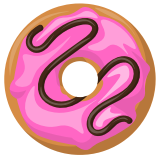	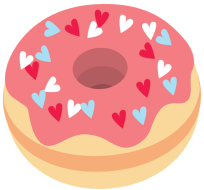

Mennyit fizettél a fánkokért?

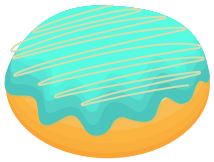	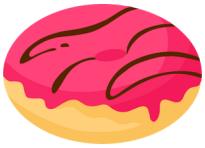	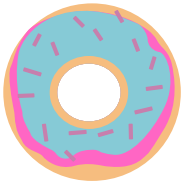	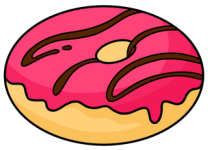	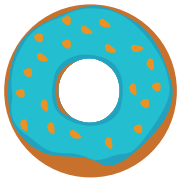
280	**190**	**360**	**270**	**330**

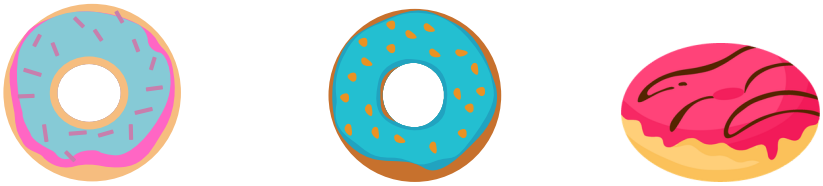	
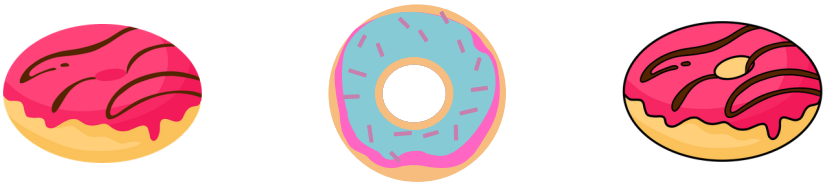	
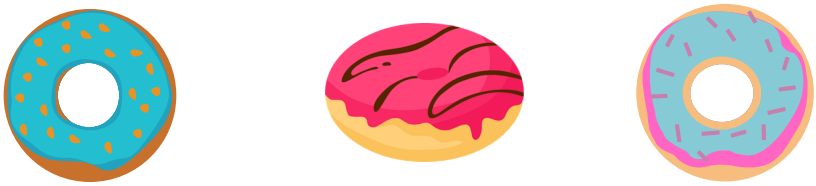	
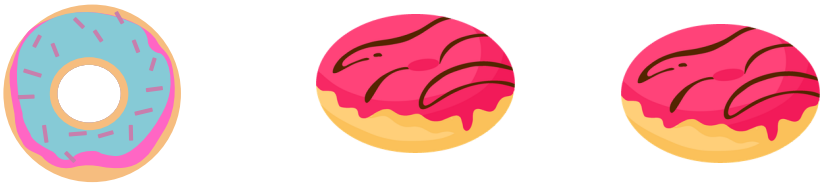	
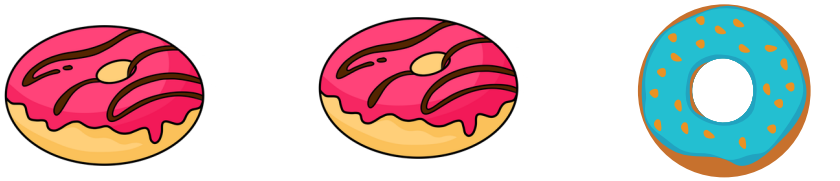	
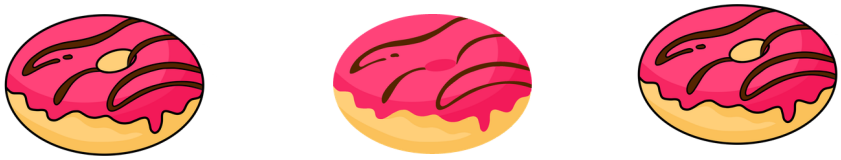	

Találd ki a fánkok értékét, majd végezd el a szorzásokat!

1	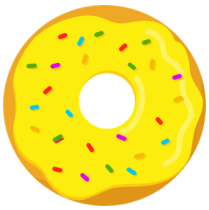	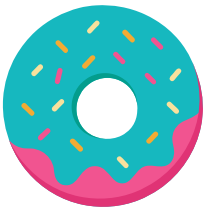	4	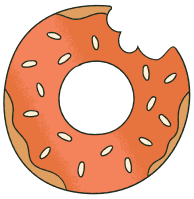
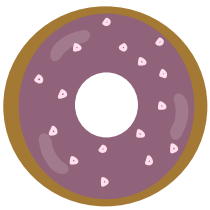	7	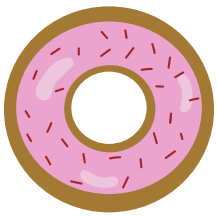	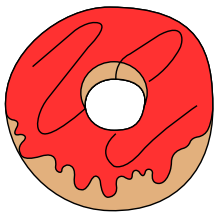	10

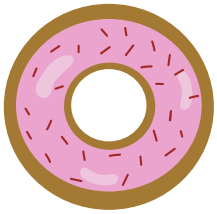	•	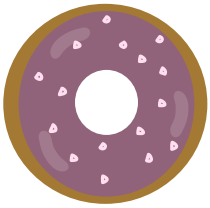	=	
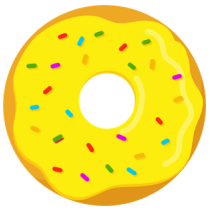	•	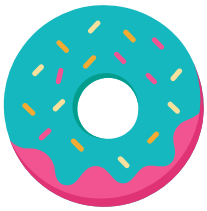	=	
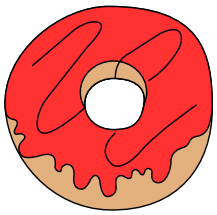	•	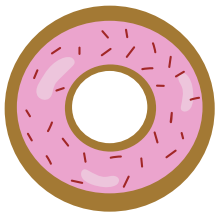	=	
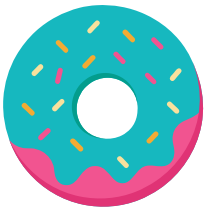	•	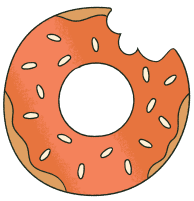	=	
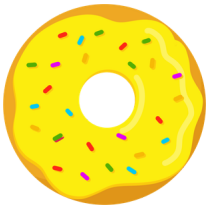	•	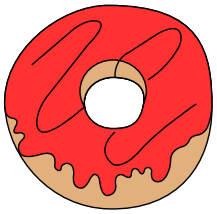	=	
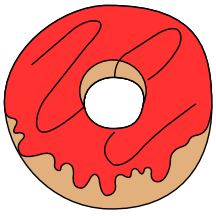	•	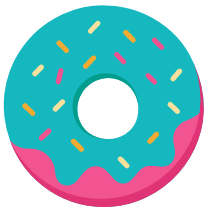	=	

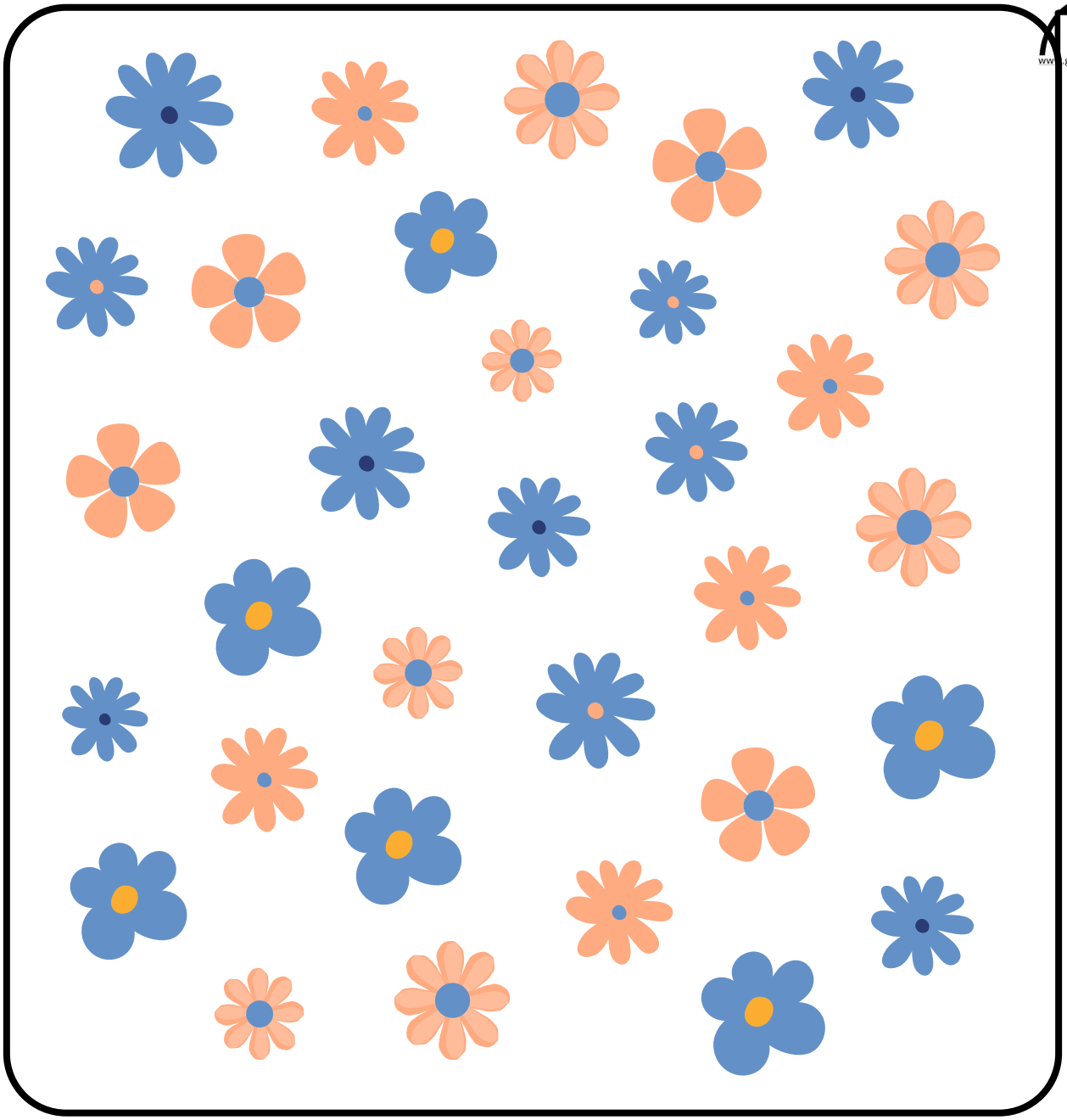

Számolj virágokat!

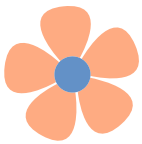	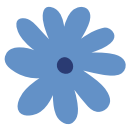	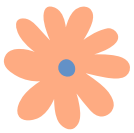	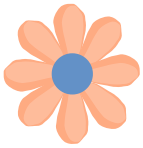	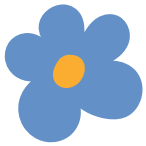	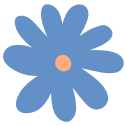

Mennyit fizettél a csokorért?

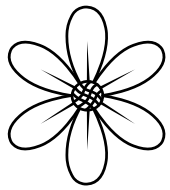	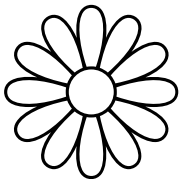	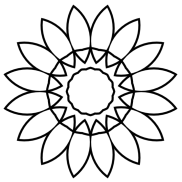	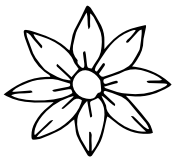	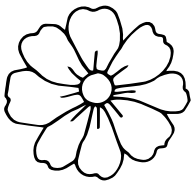
40	**90**	**60**	**20**	**50**

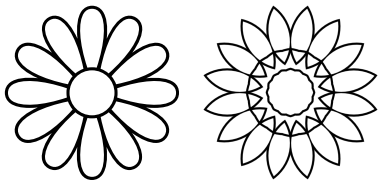		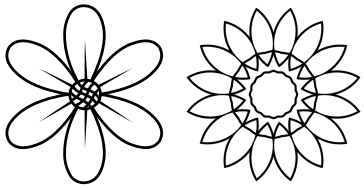	
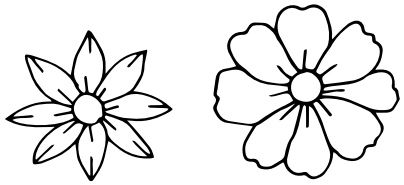		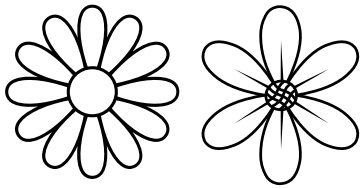	
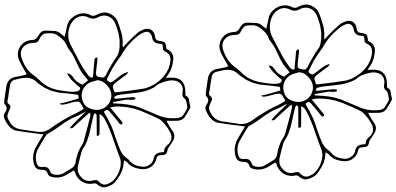		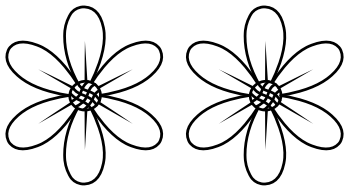	
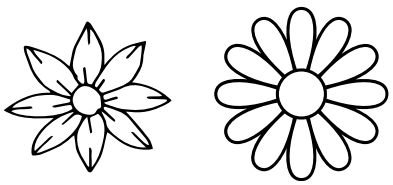		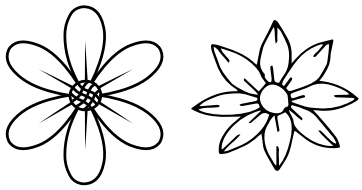	
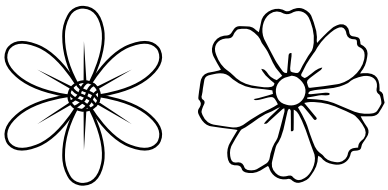		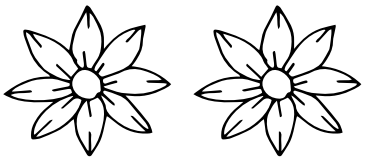	
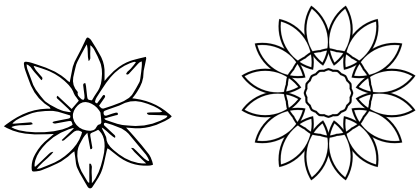		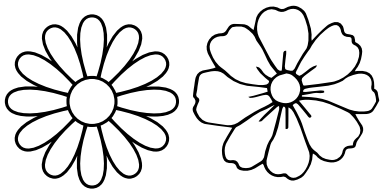	

Mennyit ér egy szál virág?

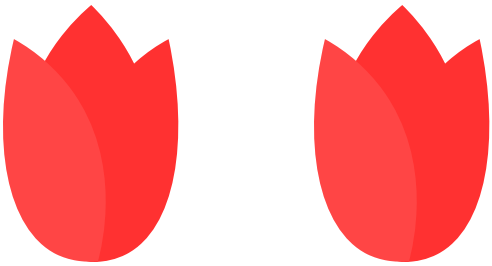		100
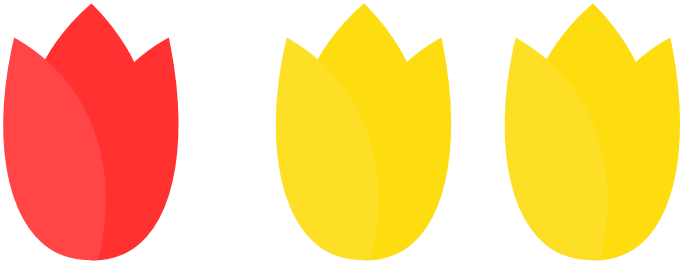		90
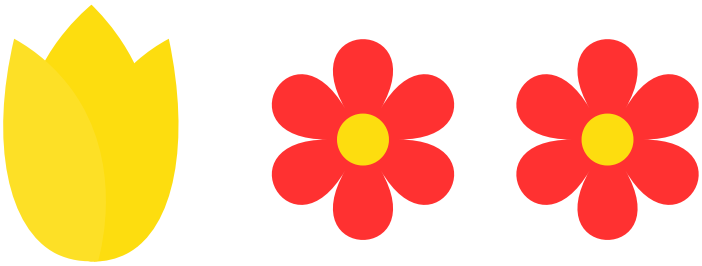		40
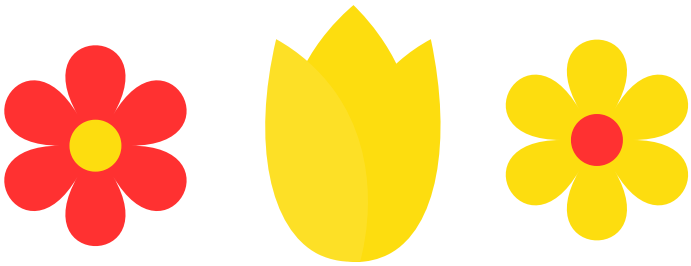		60
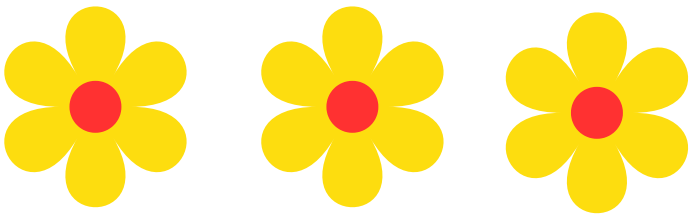		

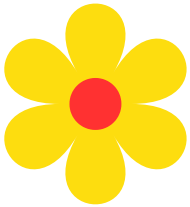		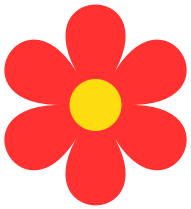	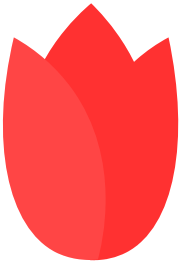

Mennyit ér a tojás?

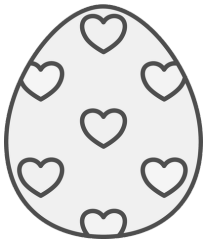 * 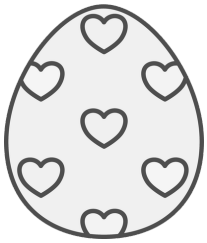		25
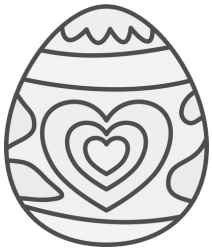 * 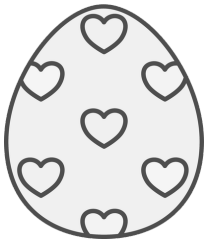		15
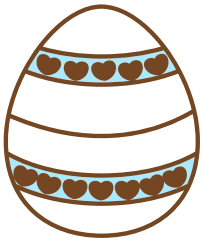 * 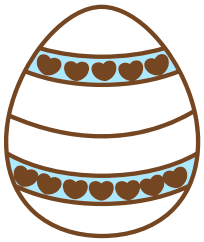 + 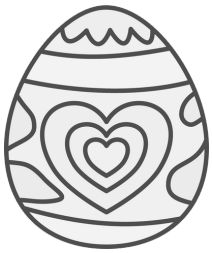		7
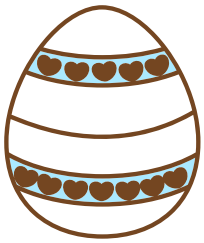 * 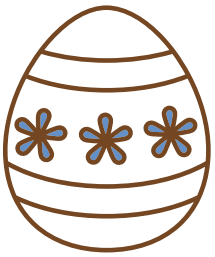		8
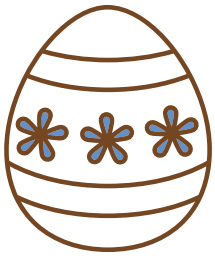 * 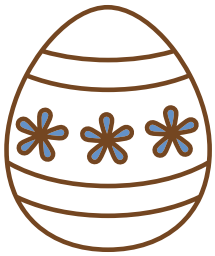		

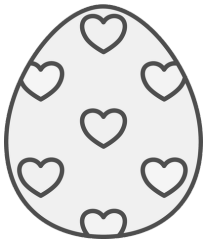	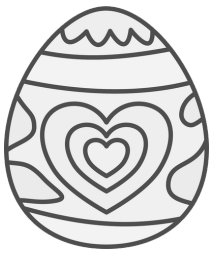	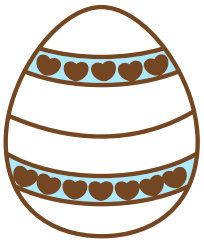	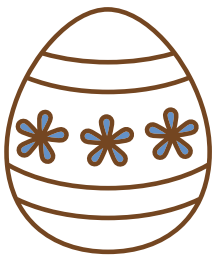

Kifizetted? Mennyibe került? Add össze a tojáson szereplő számokat! (20-as számkör)

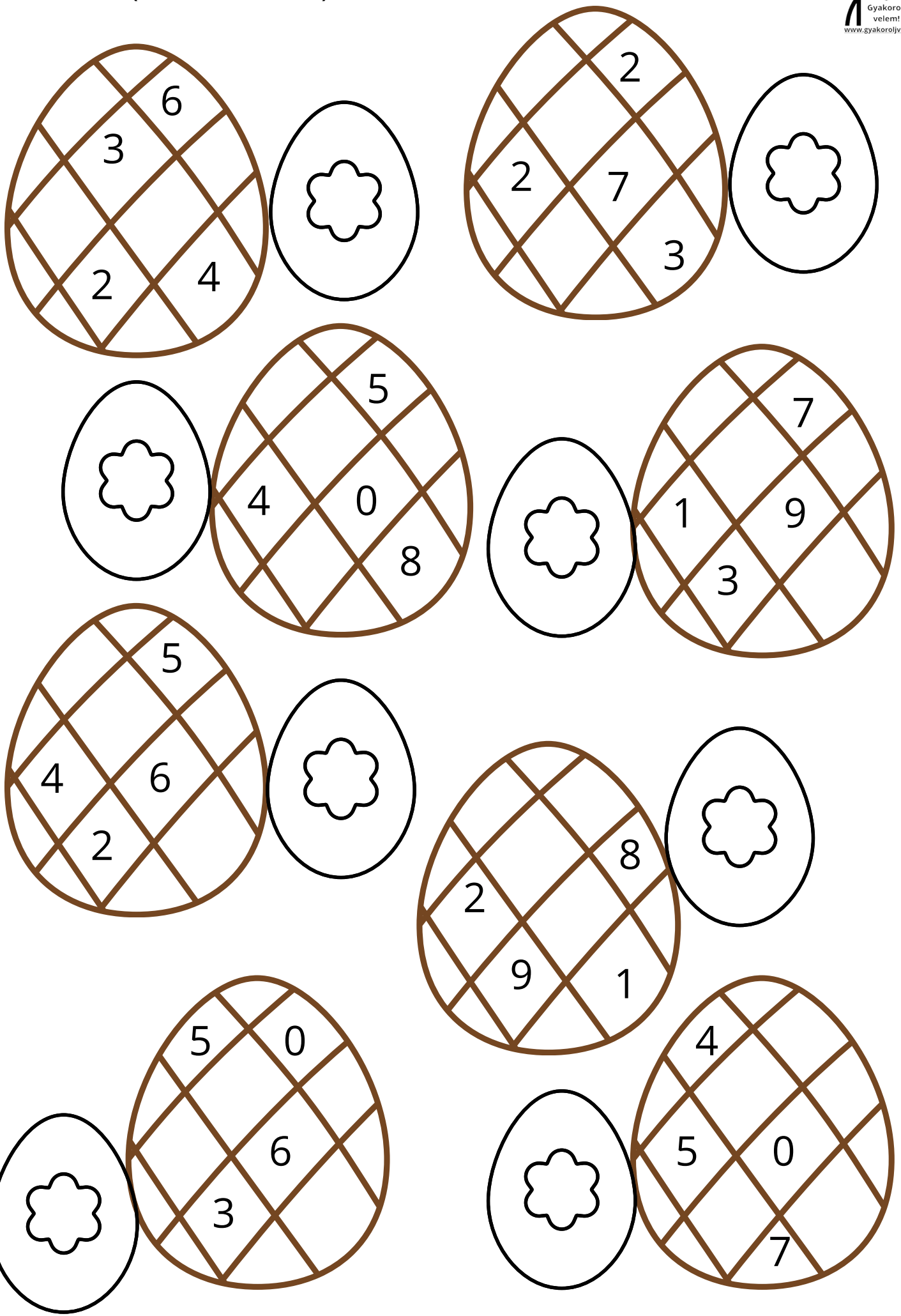

Végezd el a szorzásokat! Keresd az azonos mintájú tojásokat!

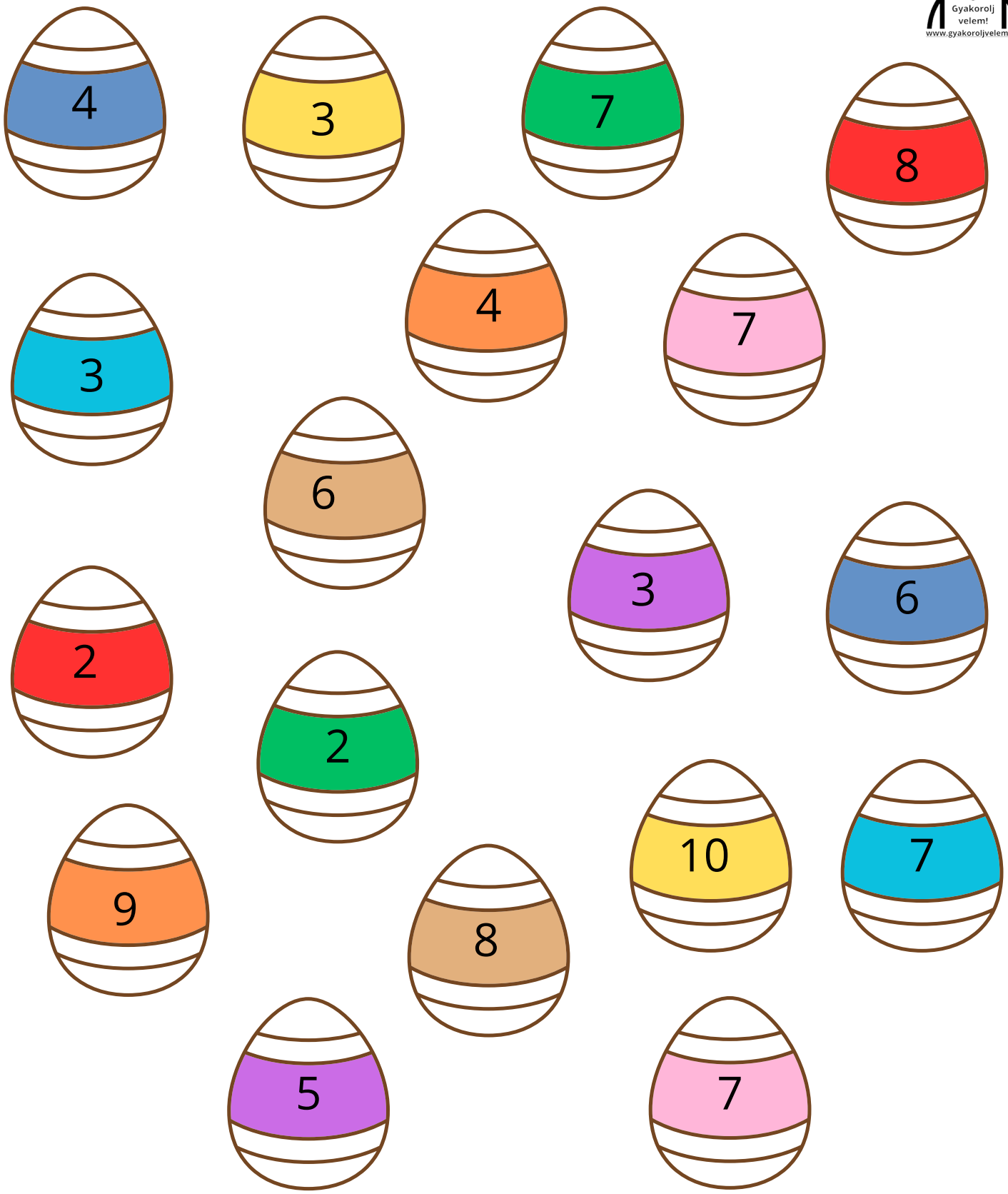

Haladj végig az úton! Az eredmény legyen: 100.

Színezz:

20+40	20+80	40+40	30+40
0+40	10+90	50+40	20+50
20+40	50+50	30+70	20+40
30+30	30+50	60+40	50+10
80+10	70+10	0+100	10+70
20+20	60+20	80+20	20+60

EISZK
Gyakorolj velem!
www.gyakoroljvelem.hu

SZÁM sudoku

Tedd a helyére a kivágott kártyákat!

	20	12	10
10	22		
12		22	20
20		10	22

20	12	22	12	10

SZÍNES ÖSSZEADÁS

Add össze a számokat! Figyelj a színekre!

65	16	45
13	81	28
93	59	68
63	27	33
46	0	27
55	78	5

				+

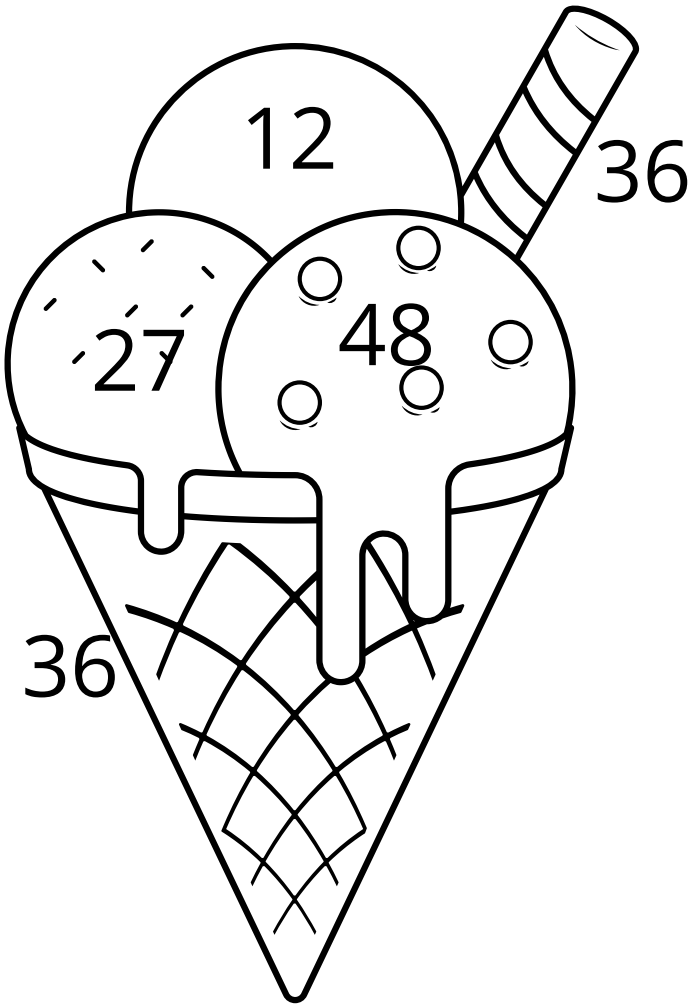

EZ A KEDVENCEM!

A jó megoldás alapján színezz!

12	6+5	7+5	6+7
36	21+13	24+12	13+24
27	21+2	19+6	15+12
48	20+18	42+2	39+9

MENNYIT ÉR A...?
Számolj!

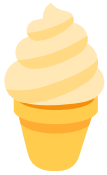	+	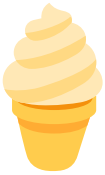	+	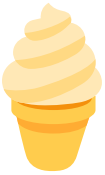	=	15
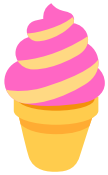	+	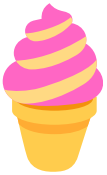	+	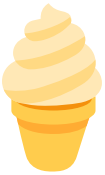	=	9
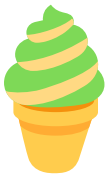	+	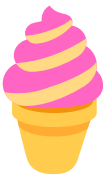	+	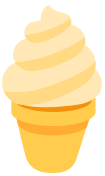	=	10
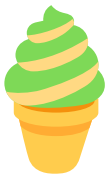	*	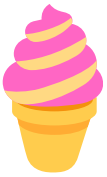	+	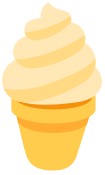	=	?

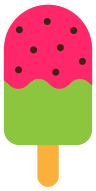	+	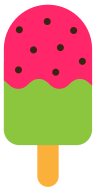	-	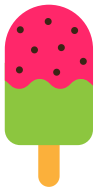	=	6
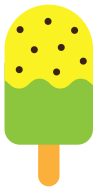	+	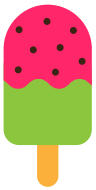	+	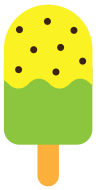	=	12
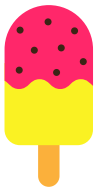	+	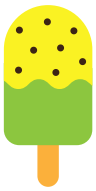	+	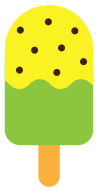	=	10
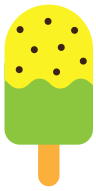	+	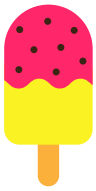	+	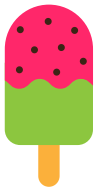	=	?

MENNYIT ÉR A...?
Számolj!

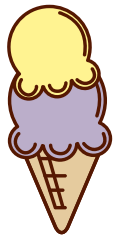	= 800	500	300
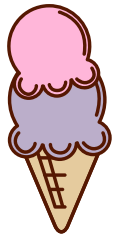	= ?	?	400
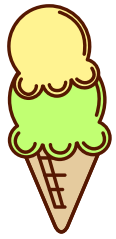	= 600	?	?

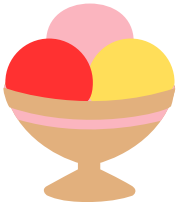	100	400	200	= 700
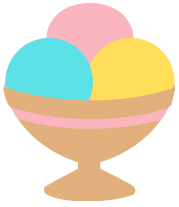	?	?	?	= 800
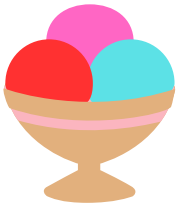	?	?	?	?
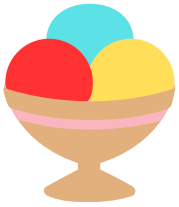	?	?	?	?

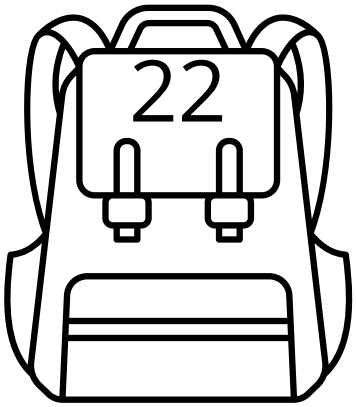

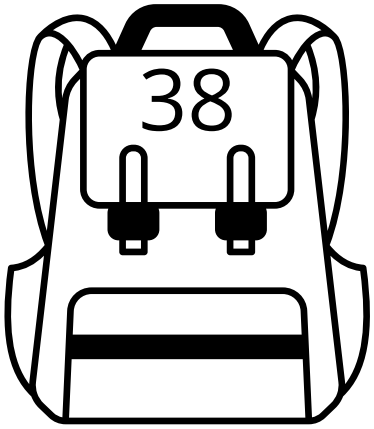

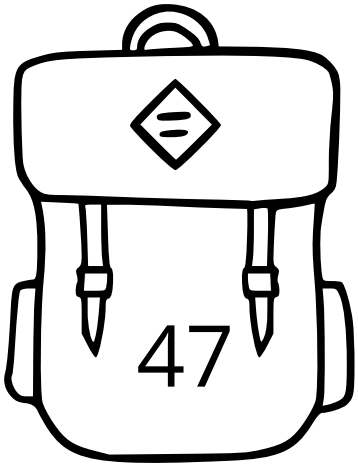

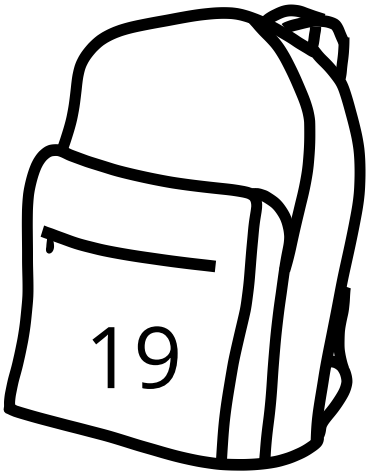

MI KERÜL A TÁSKÁBA?

Számolj! Kösd a táskához!

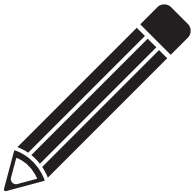	6
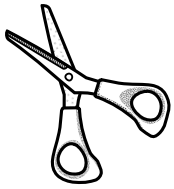	8
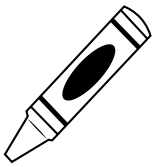	5
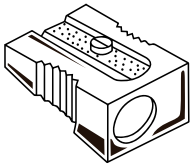	11
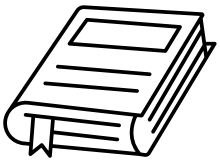	25
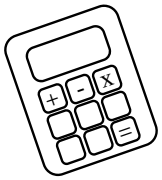	16
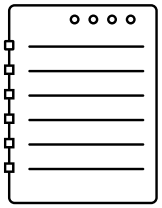	8
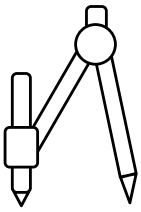	3

MENNYIT FIZETTÉL?

Számolj!

23	16	59	41	64	30
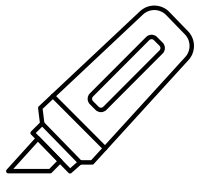	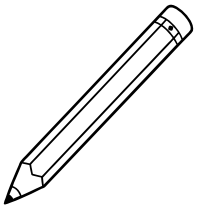	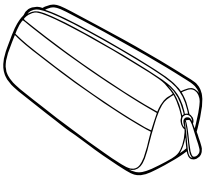	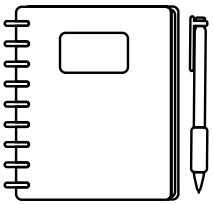	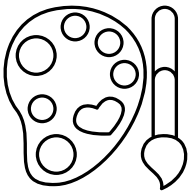	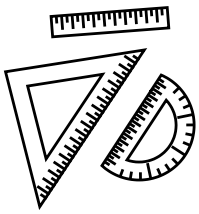

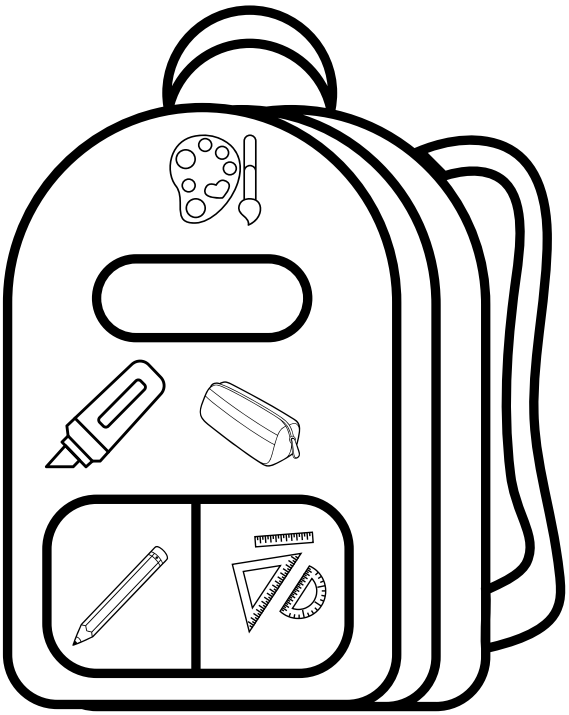

Fizettem:

___+ ___ + ___ + ___ + ___

= _____

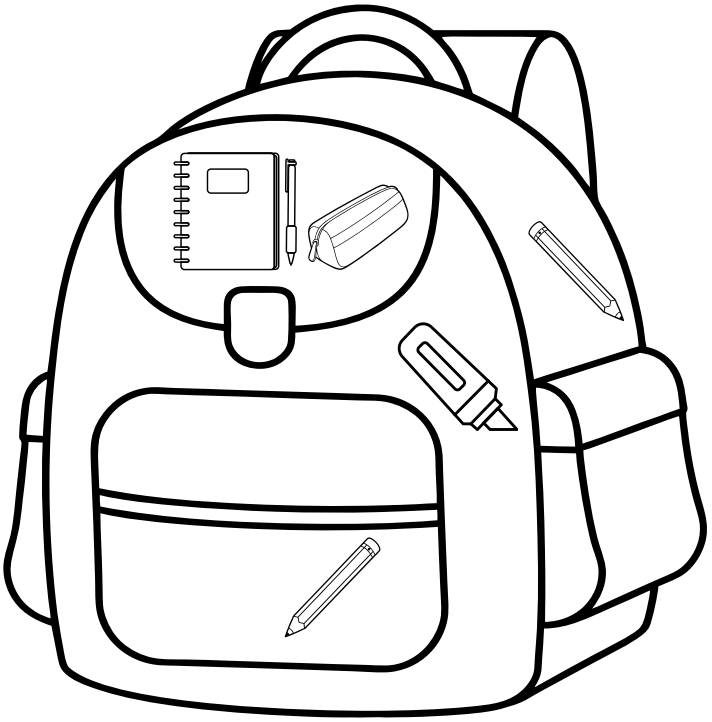

Fizettem:

___+ ___ + ___ + ___ + ___

= _____

AZ ISKOLATÁSKA ÉRTÉKE: 1000 FT

Számolj! Haladj végig az úton!

100	200	300	400	500	600
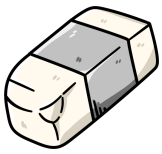	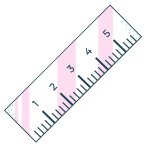	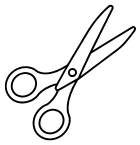	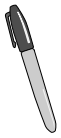	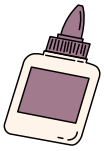	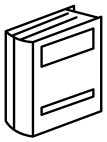

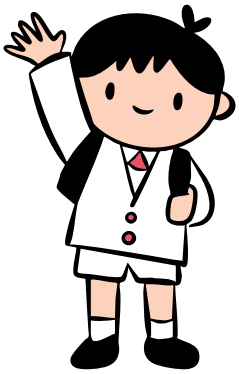

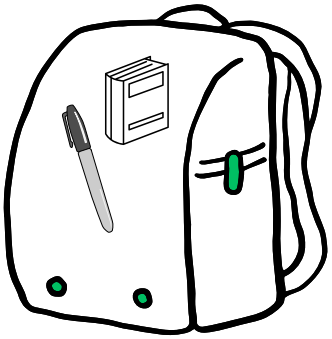

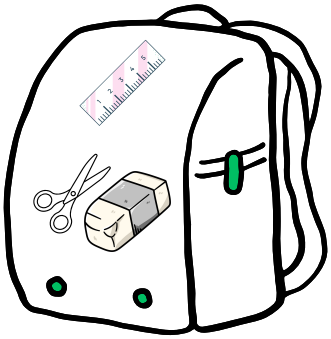

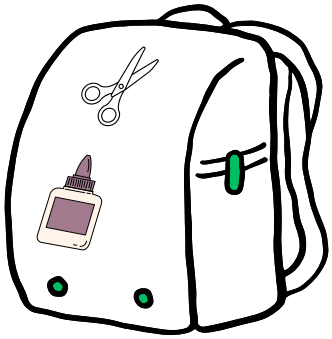

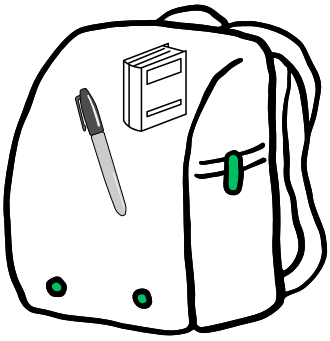

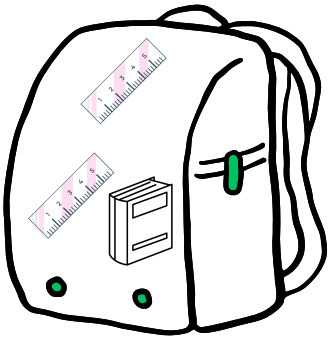

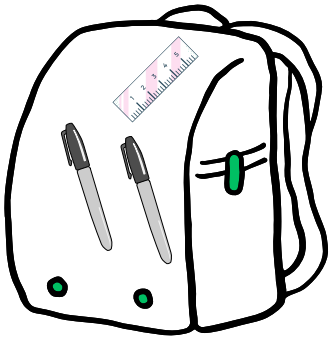

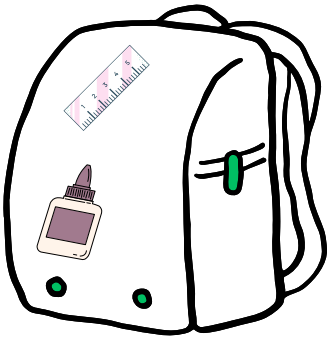

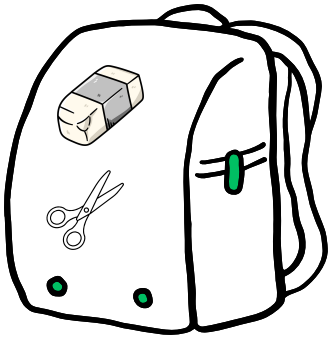

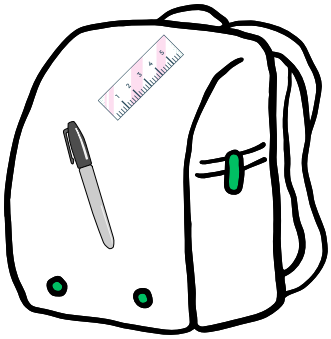

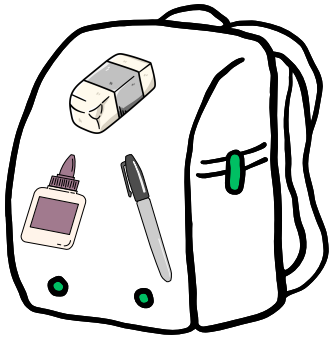

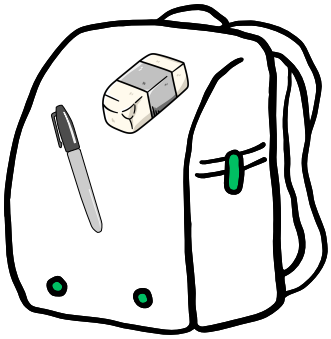

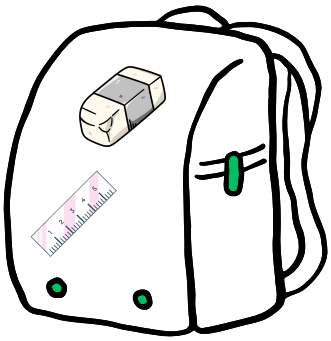

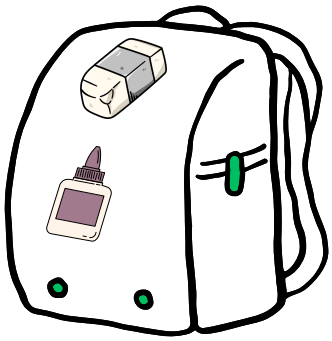

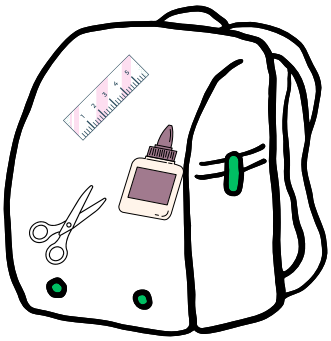

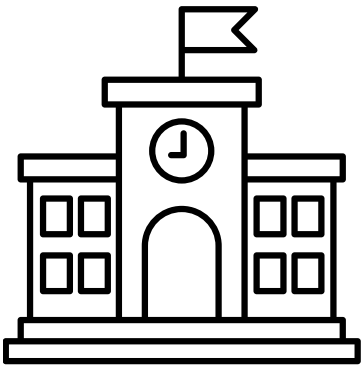

Számolj leveleket!

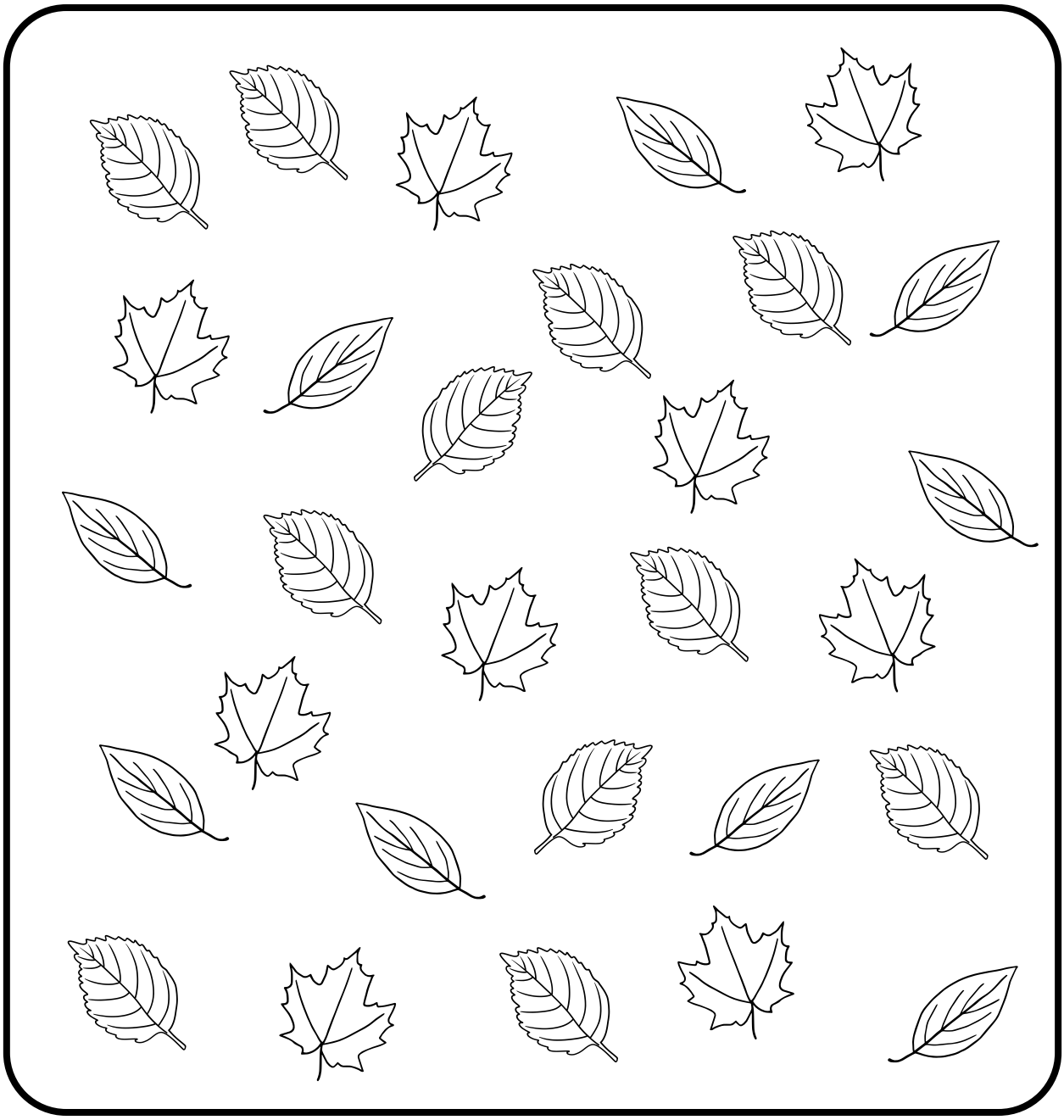

Mennyit ér?

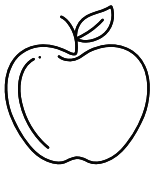	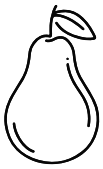	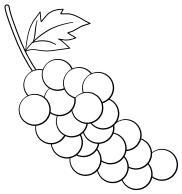	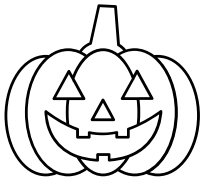	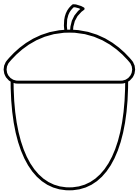
10	**38**	**23**	**44**	**56**

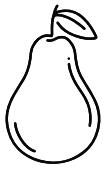	+	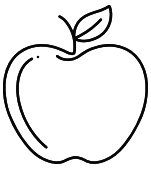	=	
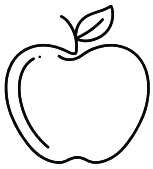	+	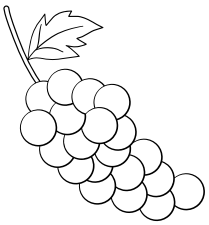	=	
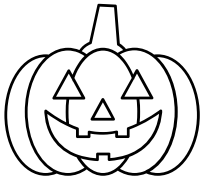	+	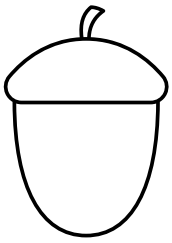	=	
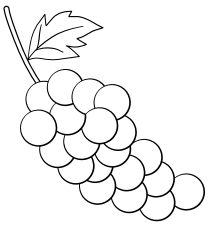	+	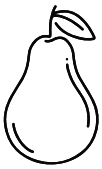	=	
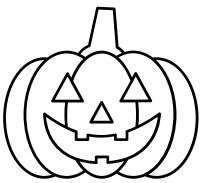	+	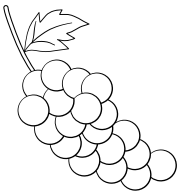	=	

Szorzás levelekkel

Keresd az egyforma leveleket!

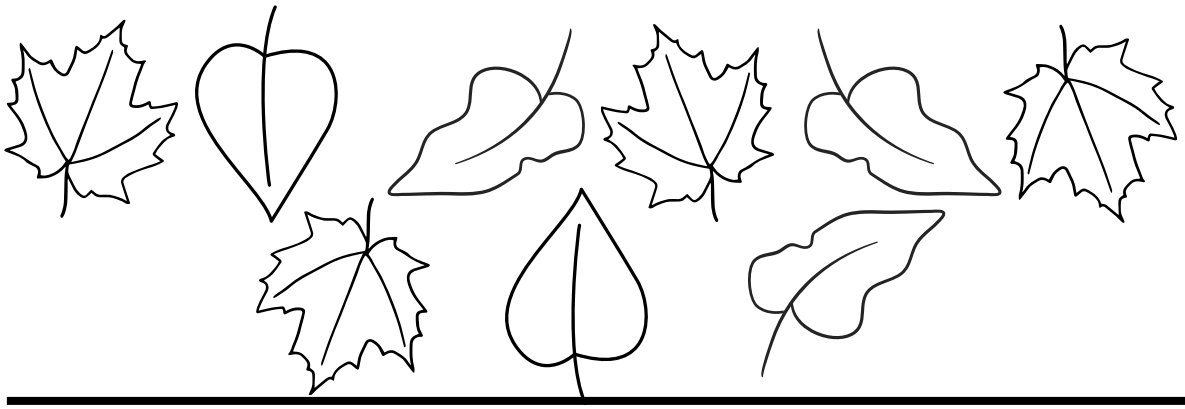

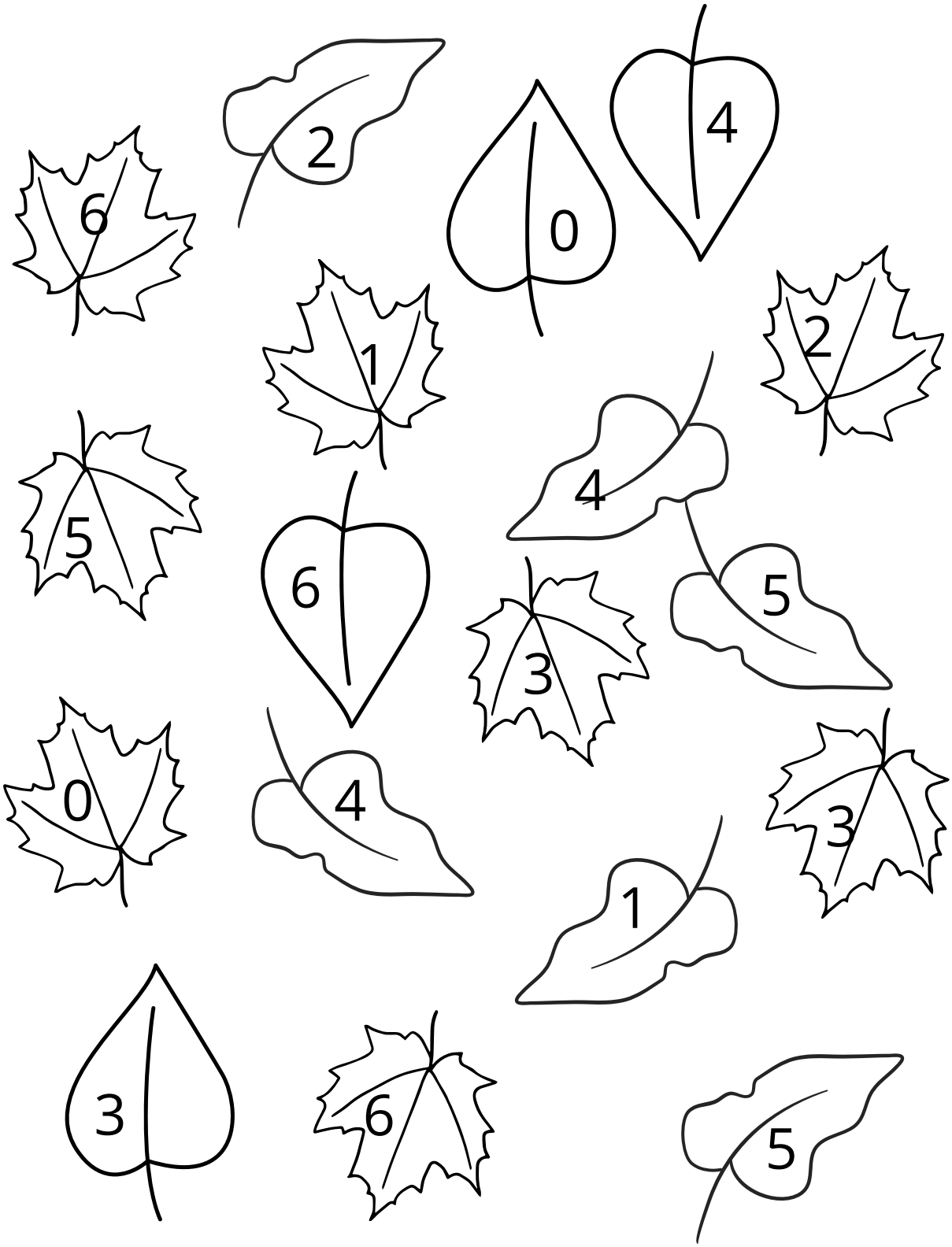

Számolj!

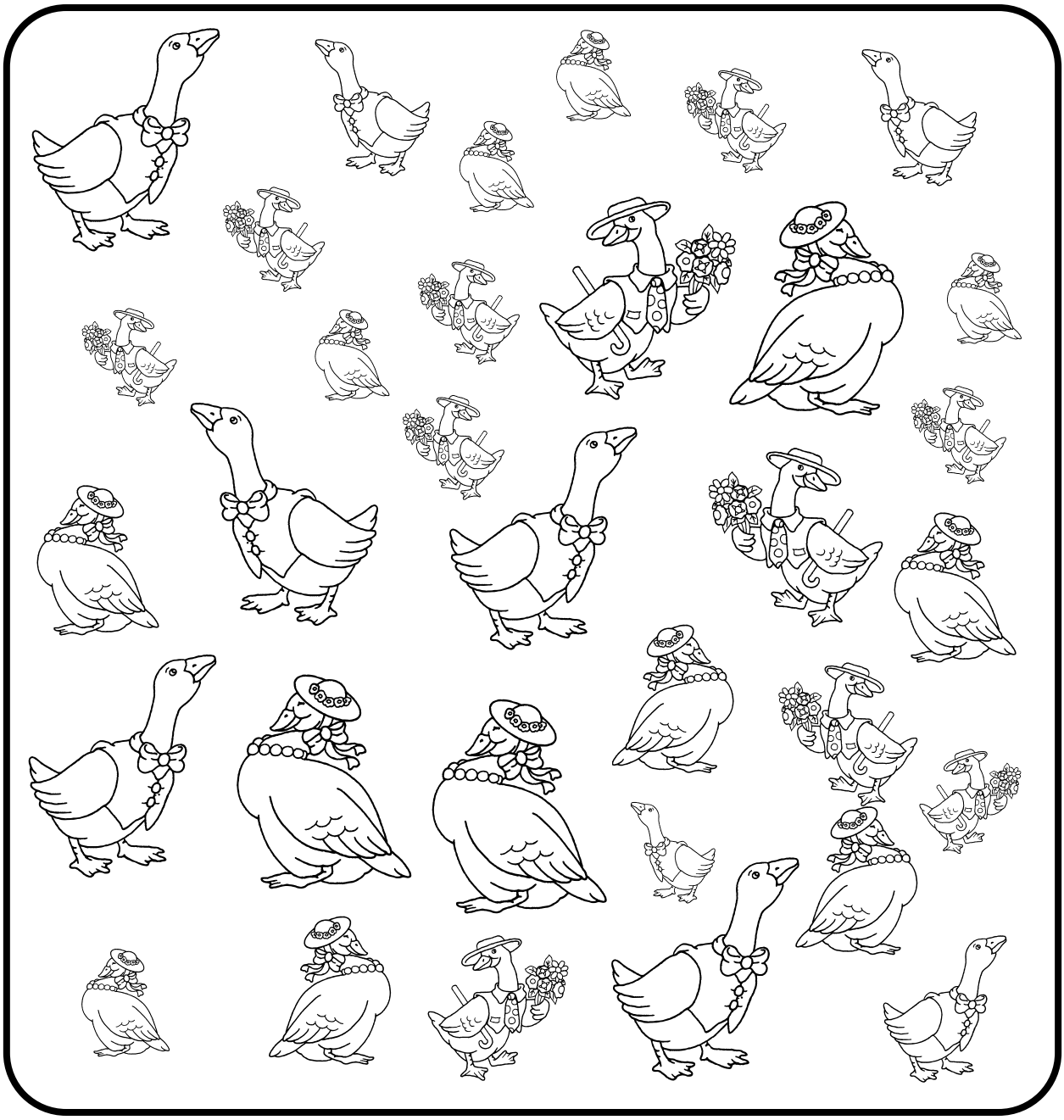

Mennyit érnek a libák? Számolj fejben!

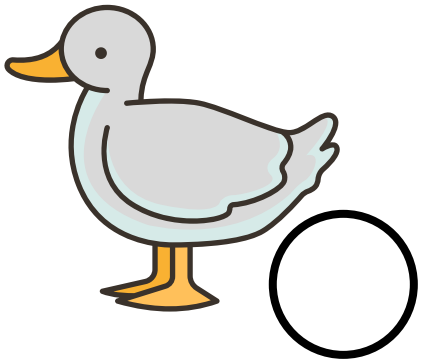

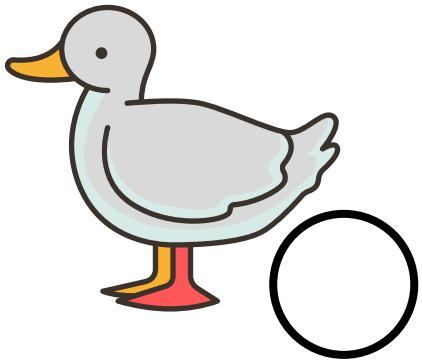

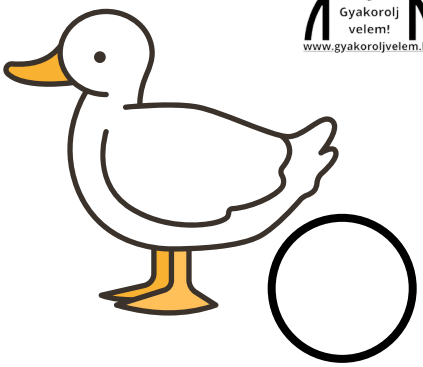

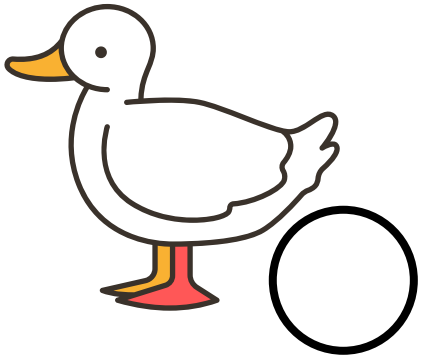

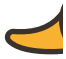	**1**
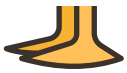	10
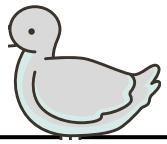	15
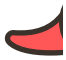	4
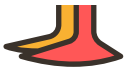	8
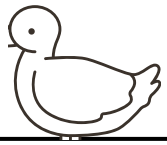	20
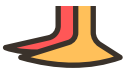	7

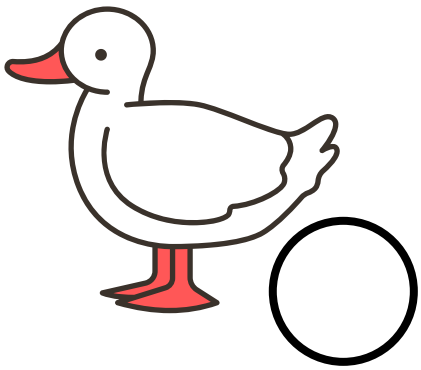

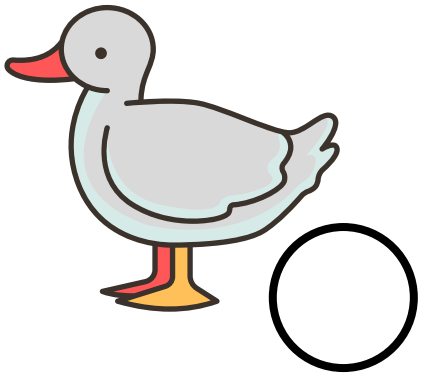

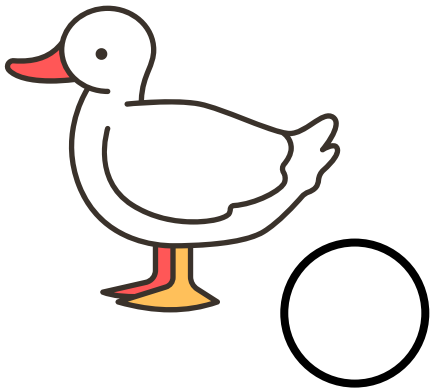

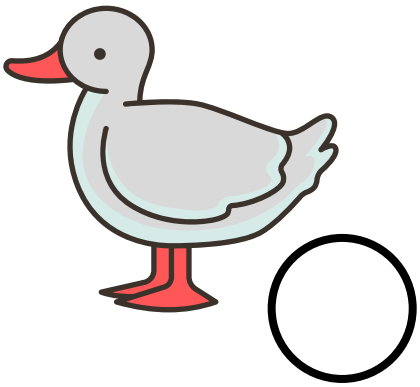

Keress párokat! Végezd el a szorzásokat!

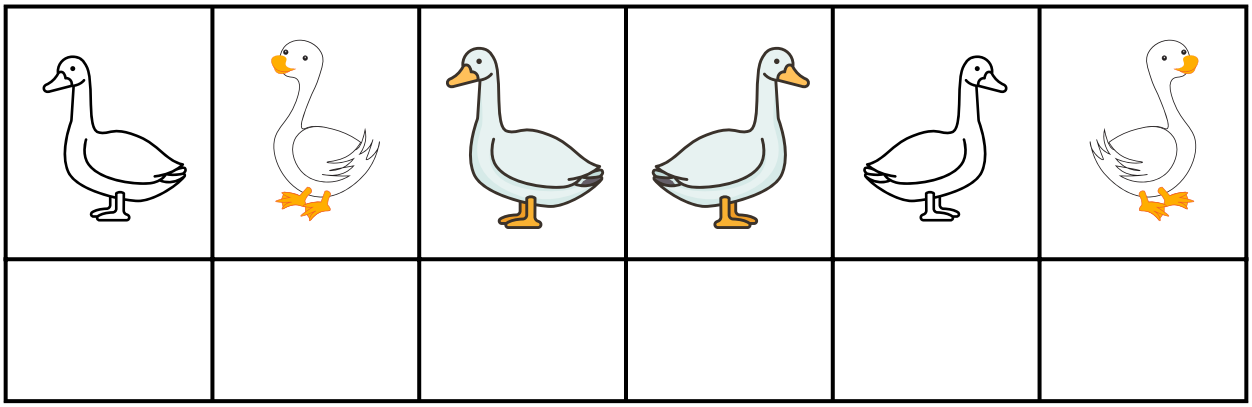

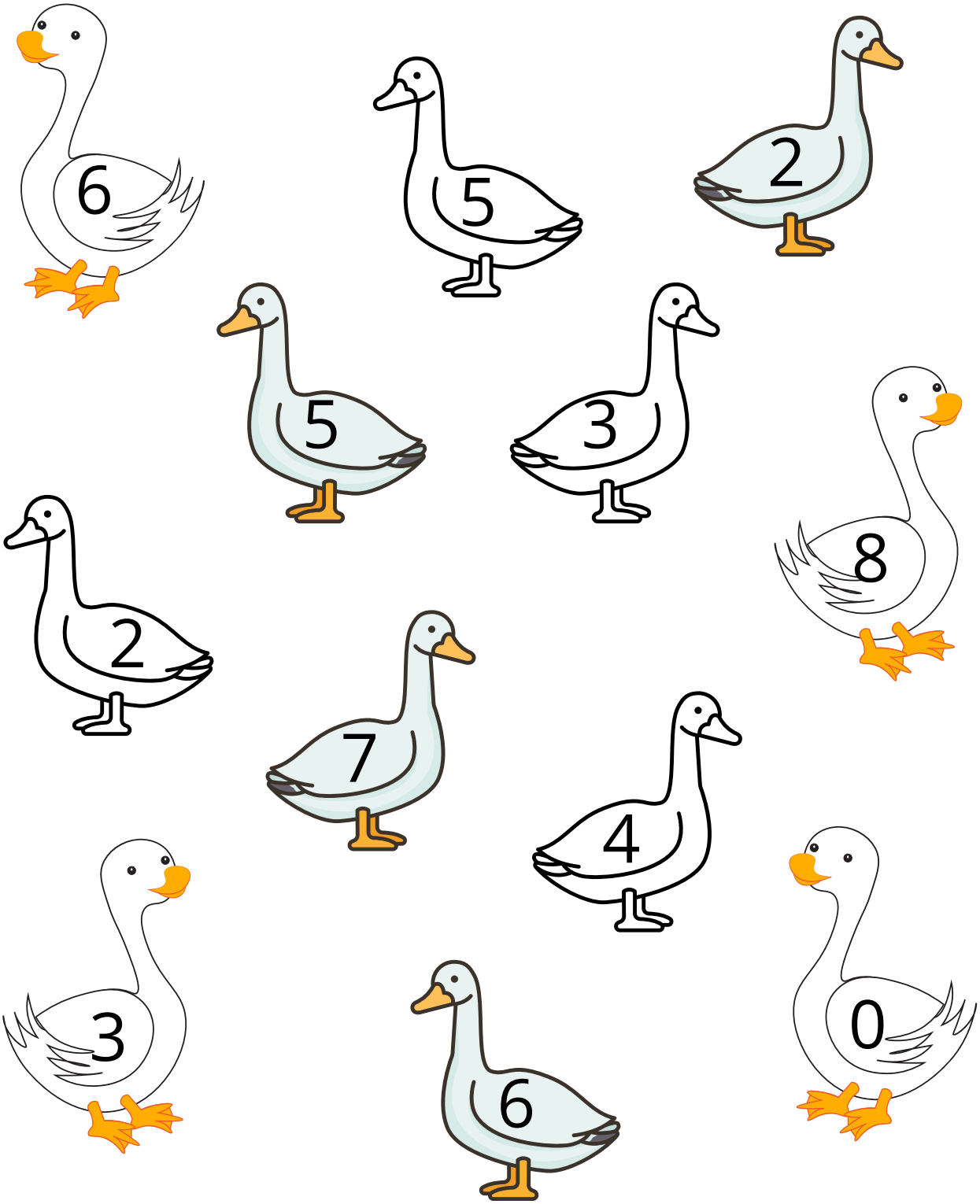

Számolj!

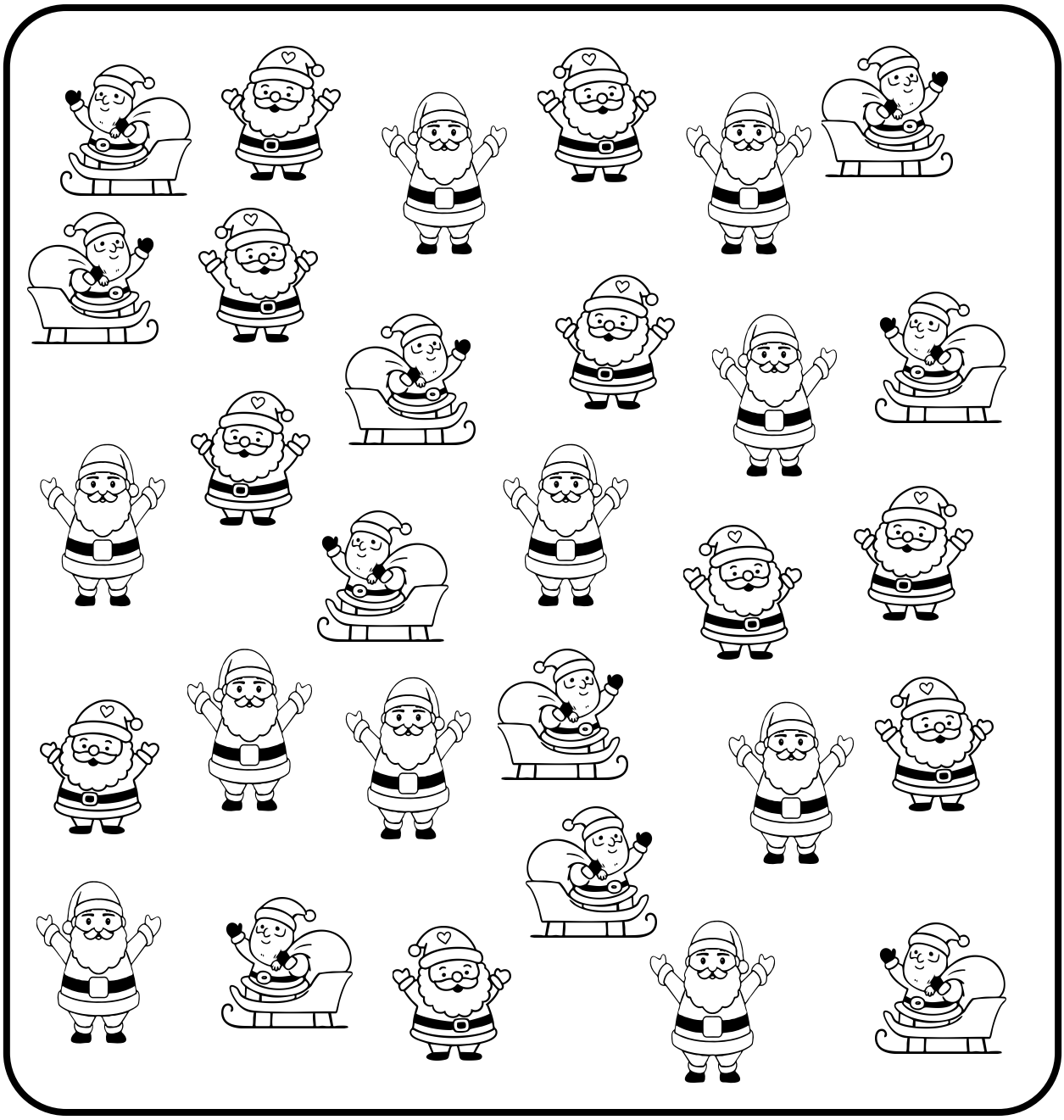

Számold ki a csomag értékét!

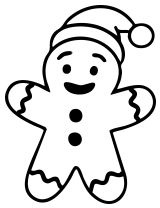	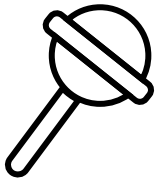	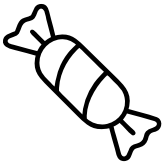	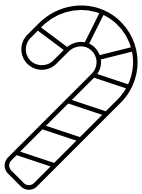	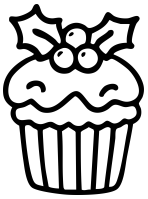
10	8	3	4	9

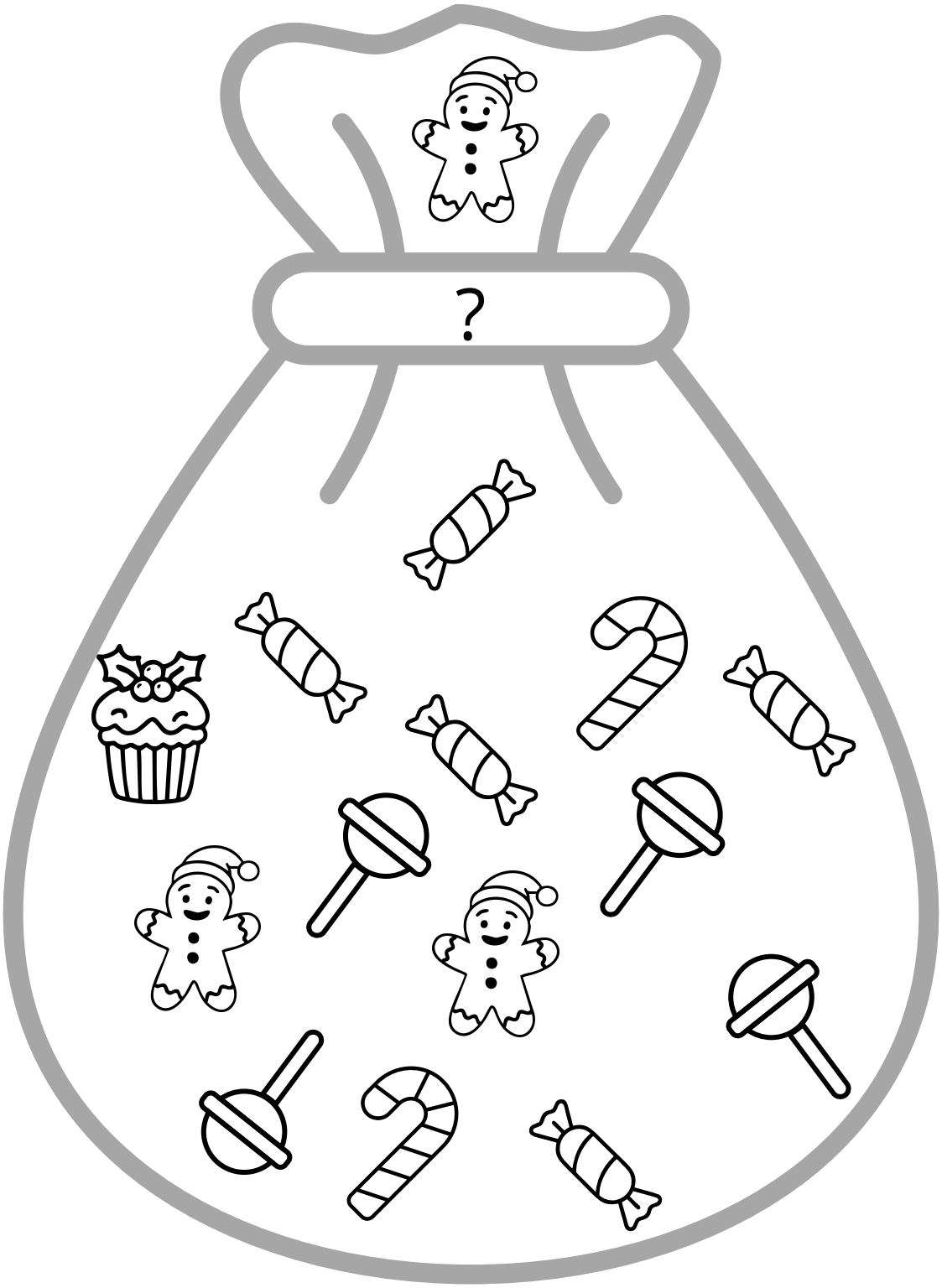

A sapkák értéke ...

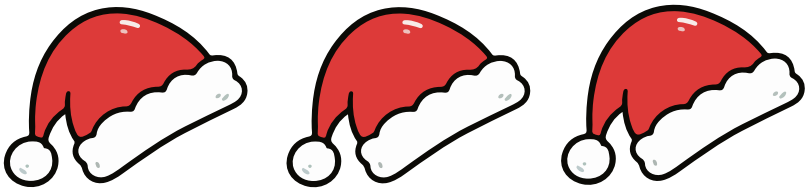	90
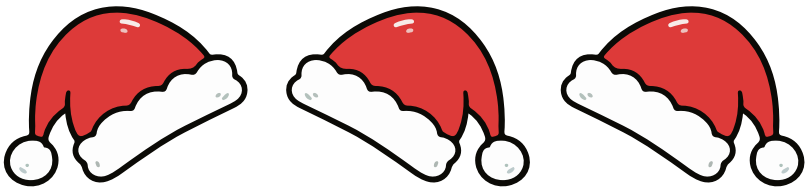	70
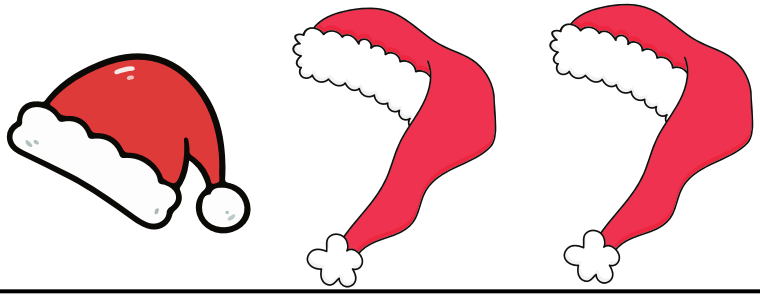	40
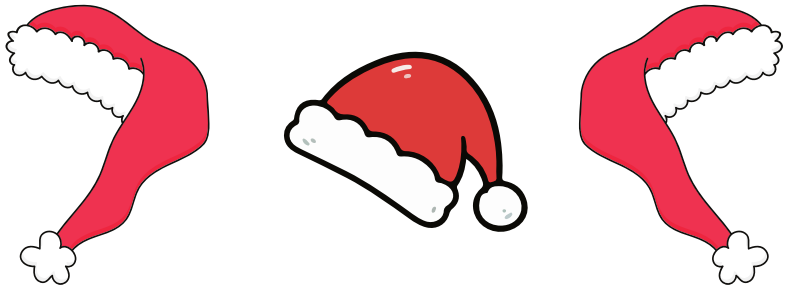	35
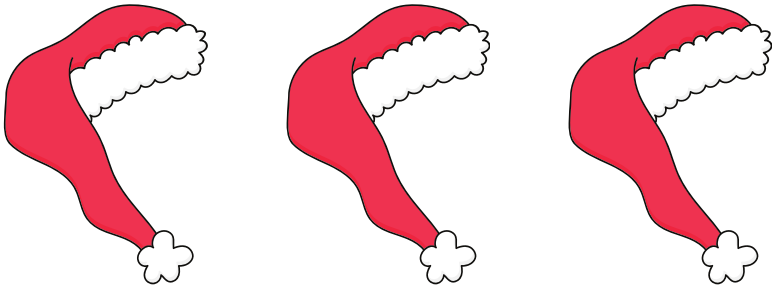	

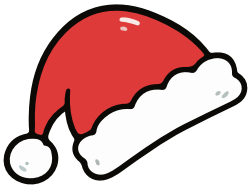	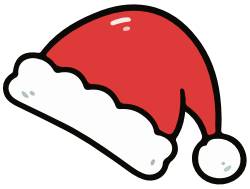	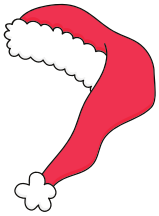	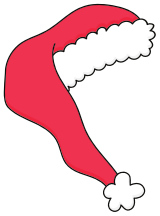