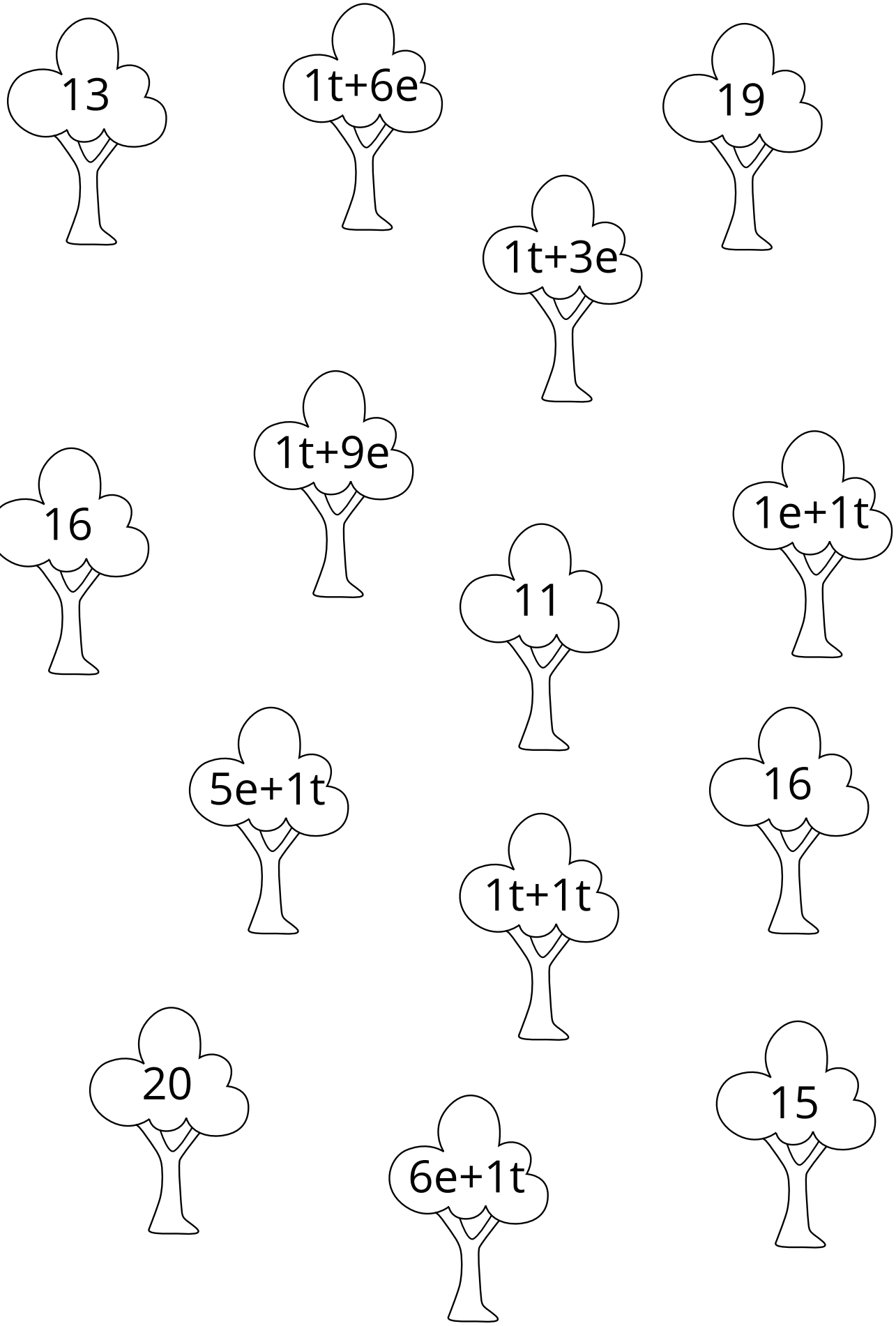

Mennyit érnek a fák? Kösd össze!- számkör:20

Rajzolj vagy húzd át! - számkör:5

EISZK
Gyakorolj velem!
www.gyakoroljvelem.hu

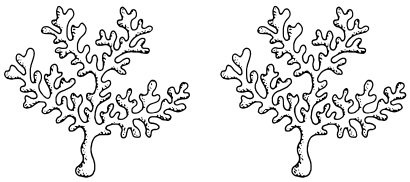	=	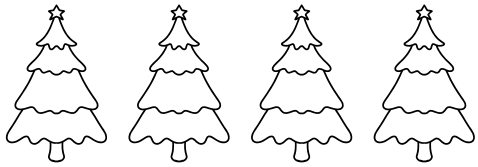
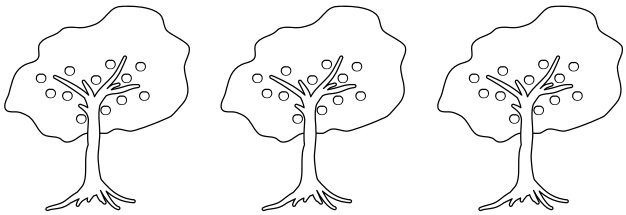	=	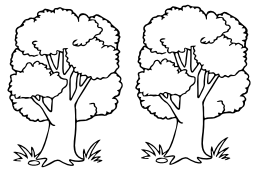
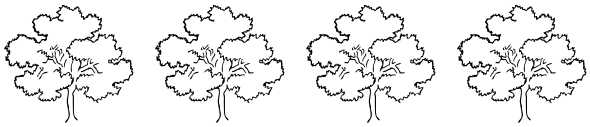	=	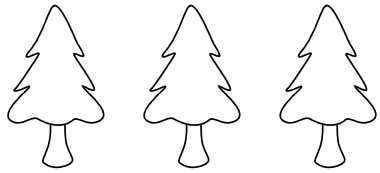
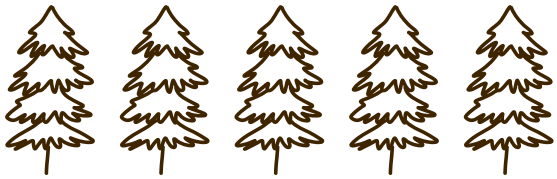	=	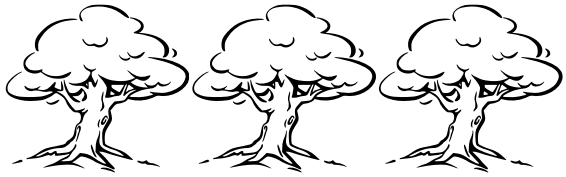
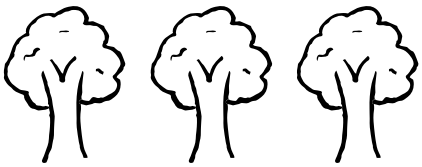	=	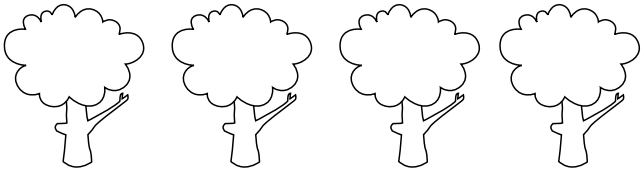
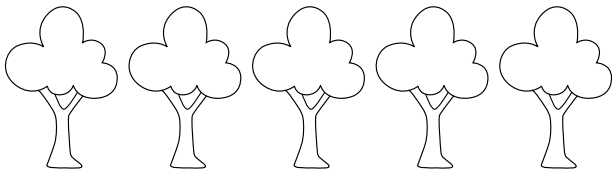	=	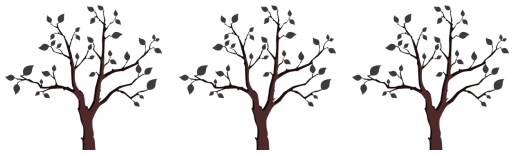
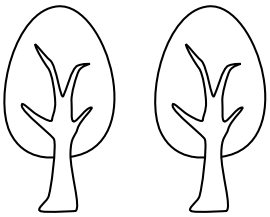	=	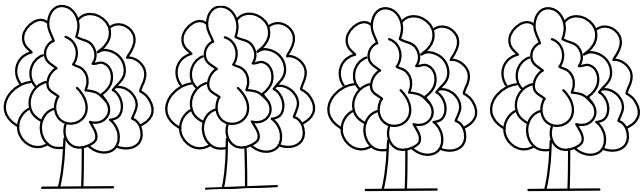
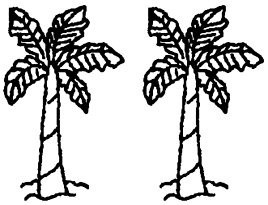	=	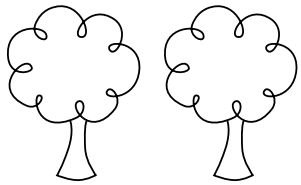

Számolj fákat! - számkör:100

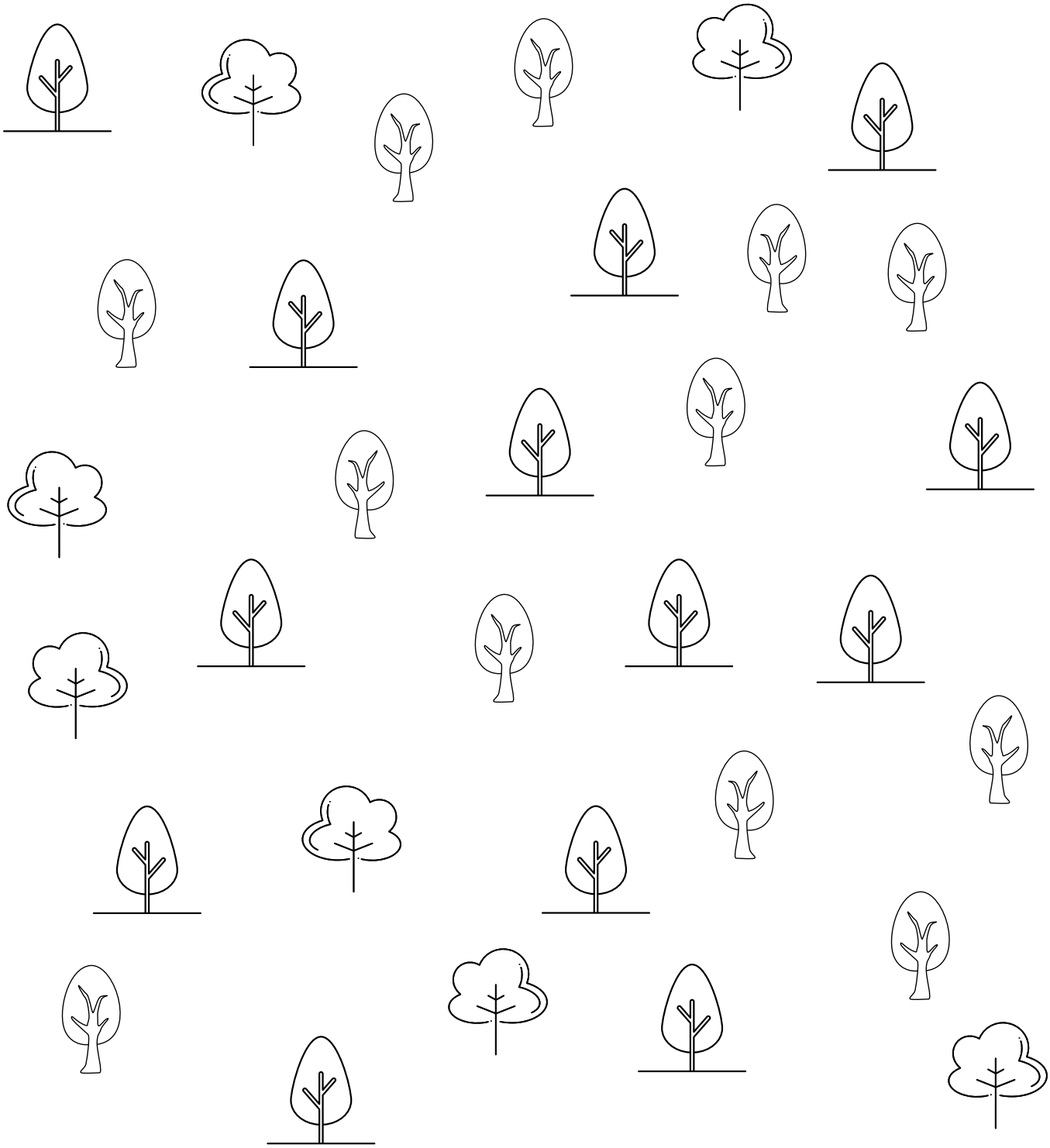

10	8	5	20	6	15
7 fa					
70					